Section 2.1

Graph the following: Include the x and y axis, the scale and 3 to 5 points.

1.

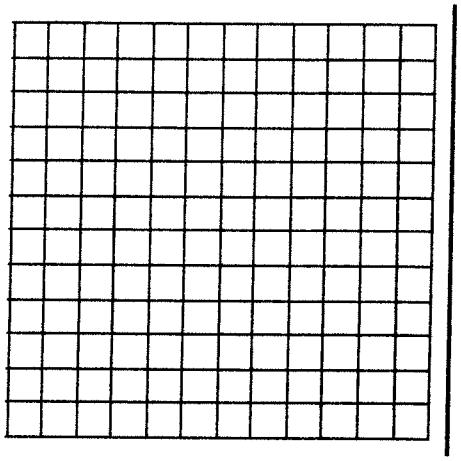

$x - 5y = -15$

2.

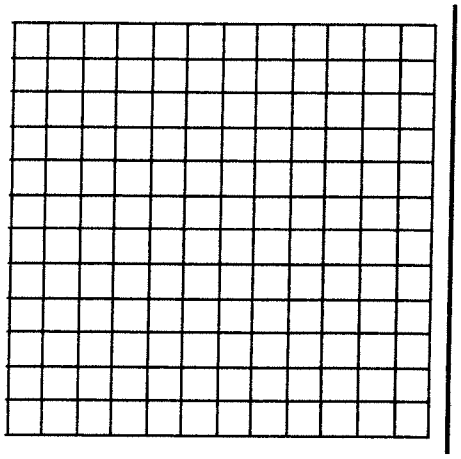

$y = \frac{1}{2}x^2$

3.

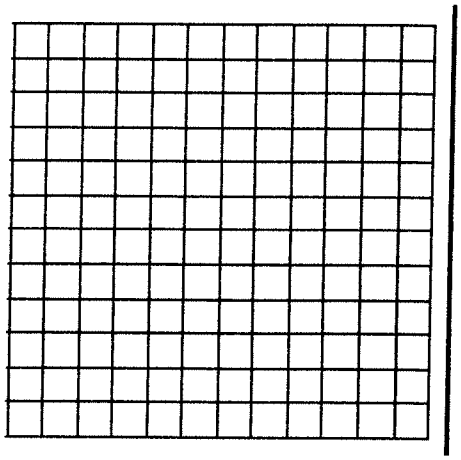

$y = -|x| + 3$

4.

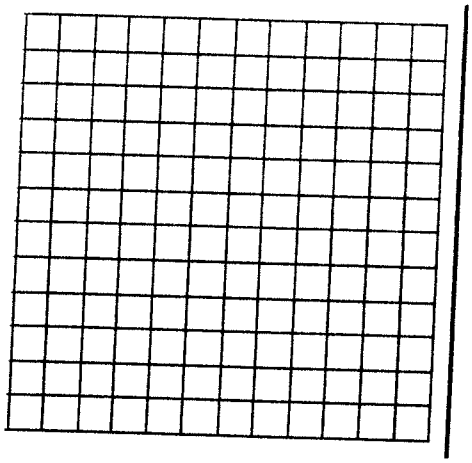

$2x + 3y = 6$

5.

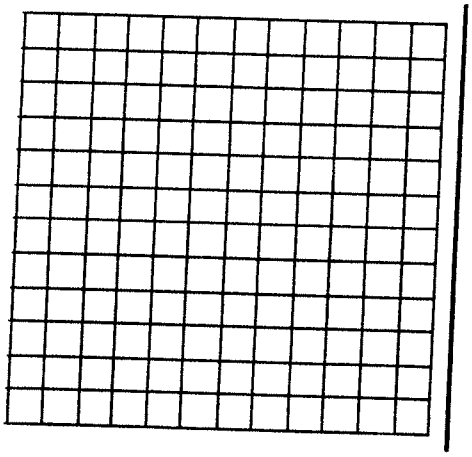

$y = x^3 - 2$

6.

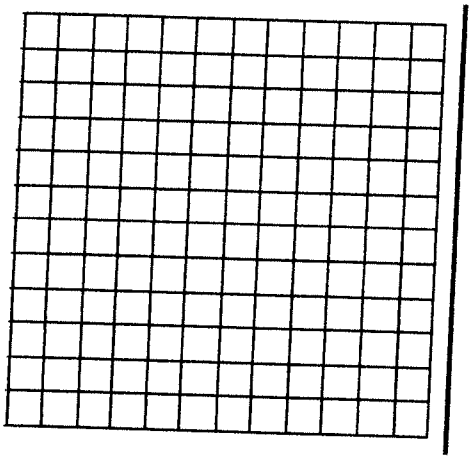

$y = -x^2 + 4$